Q. 1 – Q. 5 carry one mark each.

Q.1 The volume of a sphere of diameter 1 unit is _____ than the volume of a cube of side 1 unit.

(A) least (B) less (C) lesser (D) low

Q.2 The unruly crowd demanded that the accused be _____ without trial.

(A) hanged (B) hanging (C) hankering (D) hung

Q.3 Choose the statement(s) where the underlined word is used correctly:

(i) A <u>prone</u> is a dried plum.
(ii) He was lying <u>prone</u> on the floor.
(iii) People who eat a lot of fat are <u>prone</u> to heart disease.

(A) (i) and (iii) only (B) (iii) only (C) (i) and (ii) only (D) (ii) and (iii) only

Q.4 **Fact:** If it rains, then the field is wet.

Read the following statements:
(i) It rains
(ii) The field is not wet
(iii) The field is wet
(iv) It did not rain

Which one of the options given below is **NOT** logically possible, based on the given fact?

(A) If (iii), then (iv). (B) If (i), then (iii).

(C) If (i), then (ii). (D) If (ii), then (iv).

Q.5 A window is made up of a square portion and an equilateral triangle portion above it. The base of the triangular portion coincides with the upper side of the square. If the perimeter of the window is 6 m, the area of the window in m^2 is _____.

(A) 1.43 (B) 2.06 (C) 2.68 (D) 2.88

Previous Pathshala

Q. 6 – Q. 10 carry two marks each.

Q.6 Students taking an exam are divided into two groups, **P** and **Q** such that each group has the same number of students. The performance of each of the students in a test was evaluated out of 200 marks. It was observed that the mean of group **P** was 105, while that of group **Q** was 85. The standard deviation of group **P** was 25, while that of group **Q** was 5. Assuming that the marks were distributed on a normal distribution, which of the following statements will have the highest probability of being **TRUE**?

(A) No student in group **Q** scored less marks than any student in group **P**.

(B) No student in group **P** scored less marks than any student in group **Q**.

(C) Most students of group **Q** scored marks in a narrower range than students in group **P**.

(D) The median of the marks of group **P** is 100.

Q.7 A smart city integrates all modes of transport, uses clean energy and promotes sustainable use of resources. It also uses technology to ensure safety and security of the city, something which critics argue, will lead to a surveillance state.

Which of the following can be logically inferred from the above paragraph?

(i) All smart cities encourage the formation of surveillance states.
(ii) Surveillance is an integral part of a smart city.
(iii) Sustainability and surveillance go hand in hand in a smart city.
(iv) There is a perception that smart cities promote surveillance.

(A) (i) and (iv) only (B) (ii) and (iii) only

(C) (iv) only (D) (i) only

Q.8 Find the missing sequence in the letter series.

B, FH, LNP, _ _ _ _.

(A) SUWY (B) TUVW (C) TVXZ (D) TWXZ

Q.9 The binary operation □ is defined as $a \square b = ab+(a+b)$, where a and b are any two real numbers. The value of the identity element of this operation, defined as the number x such that $a \square x = a$, for any a, is _____.

(A) 0 (B) 1 (C) 2 (D) 10

Previous Pathshala

Q.10 Which of the following curves represents the function $y = \ln(|e^{[|\sin(|x|)|]}|)$ for $|x| < 2\pi$? Here, x represents the abscissa and y represents the ordinate.

(A)

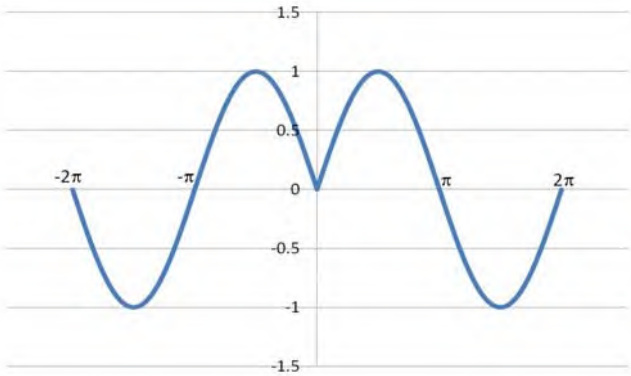

(B)

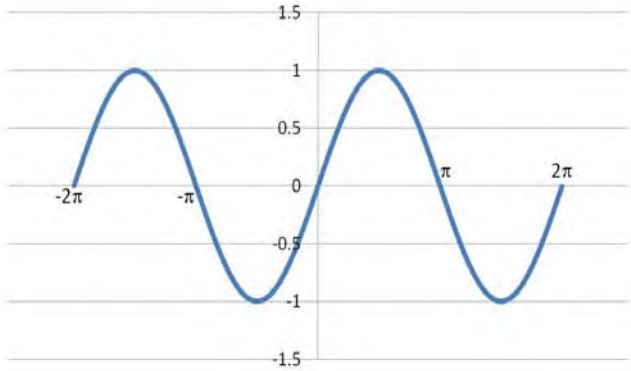

(C)

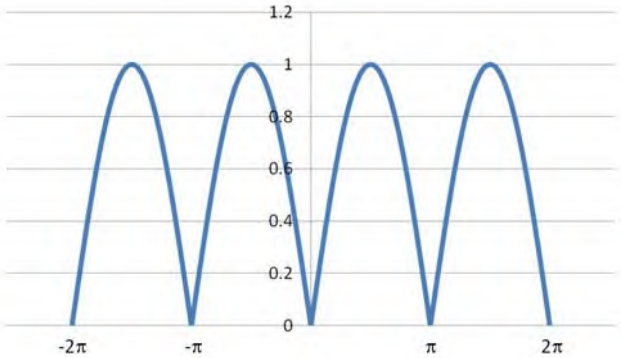

(D)

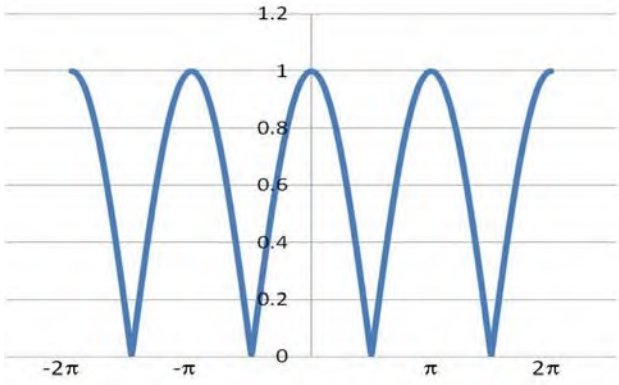

END OF THE QUESTION PAPER

Previous Pathshala

Q. 1 – Q. 25 carry one mark each.

Q.1 Which one of the following is an iterative technique for solving a system of simultaneous linear algebraic equations?

(A) Gauss elimination
(B) Gauss-Jordan
(C) Gauss-Seidel
(D) LU decomposition

Q.2 The Laplace transform of $e^{at}\sin(bt)$ is

(A) $\dfrac{b}{(s-a)^2+b^2}$
(B) $\dfrac{(s-a)}{(s-a)^2+b^2}$
(C) $\dfrac{(s-a)}{(s-a)^2-b^2}$
(D) $\dfrac{b}{(s-a)^2-b^2}$

Q.3 What are the modulus (r) and argument (θ) of the complex number $3+4i$?

(A) $r=\sqrt{7}, \quad \theta=\tan^{-1}\left(\dfrac{4}{3}\right)$
(B) $r=\sqrt{7}, \quad \theta=\tan^{-1}\left(\dfrac{3}{4}\right)$
(C) $r=5, \quad \theta=\tan^{-1}\left(\dfrac{3}{4}\right)$
(D) $r=5, \quad \theta=\tan^{-1}\left(\dfrac{4}{3}\right)$

Q.4

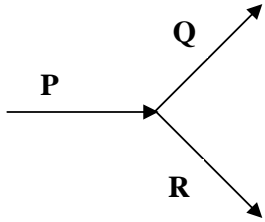

A liquid mixture of ethanol and water is flowing as inlet stream P into a stream splitter. It is split into two streams, Q and R, as shown in the figure below.

The flowrate of P, containing 30 mass% of ethanol, is 100 kg/h. What is the least number of additional specification(s) required to determine the mass flowrates and compositions (mass%) of the two exit streams?

(A) 0
(B) 1
(C) 2
(D) 3

Q.5 The partial molar enthalpy (in kJ/mol) of species 1 in a binary mixture is given by $\bar{h}_1 = 2 - 60x_2^2 + 100x_1x_2^2$, where x_1 and x_2 are the mole fractions of species 1 and 2, respectively. The partial molar enthalpy (in kJ/mol, rounded off to the first decimal place) of species 1 at infinite dilution is _____

Previous Pathshala

Q.6 For a flow through a smooth pipe, the Fanning friction factor (f) is given by $f = m\text{Re}^{-0.2}$ in the turbulent flow regime, where Re is the Reynolds number and m is a constant. Water flowing through a section of this pipe with a velocity 1 m/s results in a frictional pressure drop of 10 kPa. What will be the pressure drop across this section (in kPa), when the velocity of water is 2 m/s?

(A) 11.5 (B) 20 (C) 34.8 (D) 40

Q.7 In a cyclone separator used for separation of solid particles from a dust laden gas, the separation factor is defined as the ratio of the centrifugal force to the gravitational force acting on the particle. S_r denotes the separation factor at a location (near the wall) that is at a radial distance r from the centre of the cyclone. Which one of the following statements is INCORRECT?

(A) S_r depends on mass of the particle
(B) S_r depends on the acceleration due to gravity
(C) S_r depends on tangential velocity of the particle
(D) S_r depends on the radial location (r) of the particle

Q.8

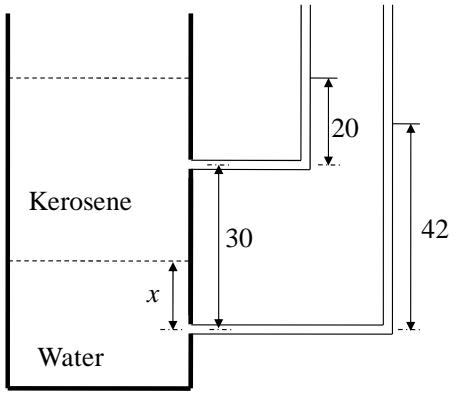

A vertical cylindrical vessel has a layer of kerosene (of density 800 kg/m^3) over a layer of water (of density 1000 kg/m^3). L-shaped glass tubes are connected to the column 30 cm apart. The interface between the two layers lies between the two points at which the L-tubes are connected. The levels (in cm) to which the liquids rise in the respective tubes are shown in the figure below.

The distance (x in cm, rounded off to the first decimal place) of the interface from the point at which the lower L-tube is connected is _____

Q.9

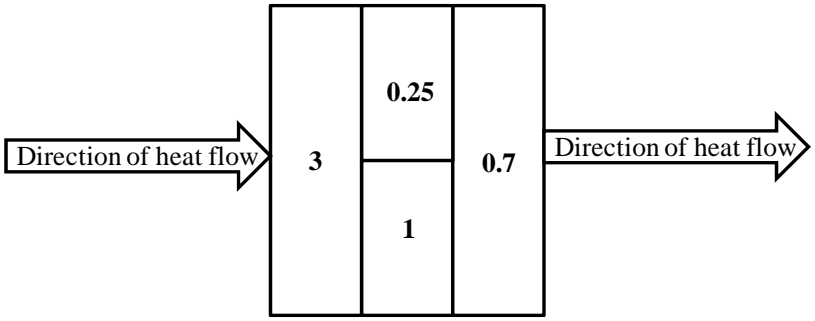

A composite wall is made of four different materials of construction in the fashion shown below. The resistance (in K/W) of each of the sections of the wall is indicated in the diagram.

The overall resistance (in K/W, rounded off to the first decimal place) of the composite wall, in the direction of heat flow, is _____

Previous Pathshala

Q.10 Steam at 100°C is condensing on a vertical steel plate. The condensate flow is laminar. The average Nusselt numbers are Nu_1 and Nu_2, when the plate temperatures are 10°C and 55°C, respectively. Assume the physical properties of the fluid and steel to remain constant within the temperature range of interest. Using Nusselt equations for film-type condensation, what is the value of the ratio $\frac{Nu_2}{Nu_1}$?

(A) 0.5 (B) 0.84 (C) 1.19 (D) 1.41

Q.11 A binary liquid mixture of benzene and toluene contains 20 mol% of benzene. At 350 K the vapour pressures of pure benzene and pure toluene are 92 kPa and 35 kPa, respectively. The mixture follows Raoult's law. The equilibrium vapour phase mole fraction (rounded off to the second decimal place) of benzene in contact with this liquid mixture at 350 K is _____

Q.12 Match the dimensionless numbers in **Group-1** with the ratios in **Group-2**.

	Group-1		**Group-2**
P	Biot number	I	$\frac{\text{buoyancy force}}{\text{viscous force}}$
Q	Schmidt number	II	$\frac{\text{internal thermal resistance of a solid}}{\text{boundary layer thermal resistance}}$
R	Grashof number	III	$\frac{\text{momentum diffusivity}}{\text{mass diffusivity}}$

(A) P-II, Q-I, R-III (B) P-I, Q-III, R-II
(C) P-III, Q-I, R-II (D) P-II, Q-III, R-I

Q.13 For what value of Lewis number, the wet-bulb temperature and adiabatic saturation temperature are nearly equal?

(A) 0.33 (B) 0.5 (C) 1 (D) 2

Q.14 For a non-catalytic homogeneous reaction A ⟶ B, the rate expression at 300 K is $-r_A\ (\text{mol m}^{-3}s^{-1}) = \frac{10C_A}{1+5C_A}$, where C_A is the concentration of A (in mol/m^3). Theoretically, the upper limit for the magnitude of the reaction rate ($-r_A$ in mol m$^{-3}s^{-1}$, rounded off to the first decimal place) at 300 K is _____

Previous Pathshala

Q.15

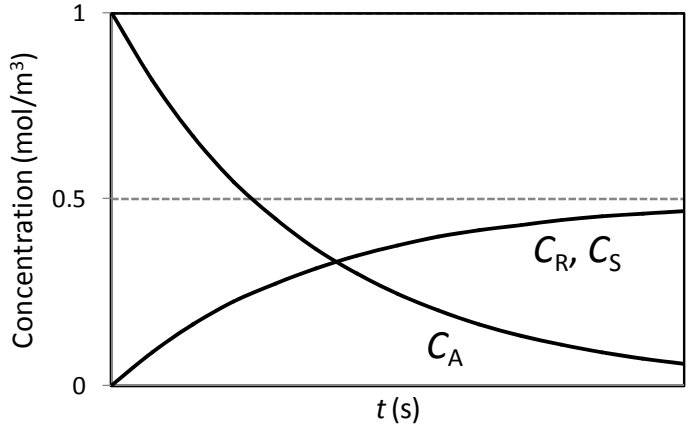

The variations of the concentrations (C_A, C_R and C_S) for three species (A, R and S) with time, in an isothermal homogeneous batch reactor are shown in the figure below.

Select the reaction scheme that correctly represents the above plot. The numbers in the reaction schemes shown below, represent the first order rate constants in unit of s^{-1}.

(A)

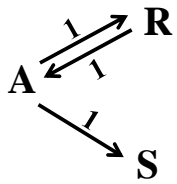

(B)

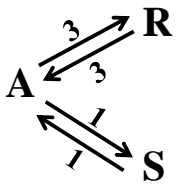

(C)

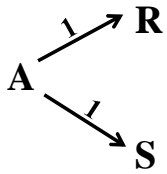

(D)

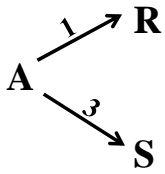

Q.16 Hydrogen iodide decomposes through the reaction $2HI \leftrightharpoons H_2 + I_2$. The value of the universal gas constant R is 8.314 J $mol^{-1}K^{-1}$. The activation energy for the forward reaction is 184000 J mol^{-1}. The ratio (rounded off to the first decimal place) of the forward reaction rate at 600 K to that at 550 K is _____

Q.17 Match the instruments in **Group-1** with process variables in **Group-2**.

	Group-1		**Group-2**
P	Conductivity meter	I	Flow
Q	Turbine meter	II	Pressure
R	Piezoresistivity element	III	Composition

(A) P-II, Q-I, R-III
(B) P-II, Q-III, R-I
(C) P-III, Q-II, R-I
(D) P-III, Q-I, R-II

Previous Pathshala

Q.18 What is the order of response exhibited by a U-tube manometer?

(A) Zero order
(B) First order
(C) Second order
(D) Third order

Q.19 A system exhibits inverse response for a unit step change in the input. Which one of the following statement must necessarily be satisfied?

(A) The transfer function of the system has at least one negative pole
(B) The transfer function of the system has at least one positive pole
(C) The transfer function of the system has at least one negative zero
(D) The transfer function of the system has at least one positive zero

Q.20 Two design options for a distillation system are being compared based on the total annual cost. Information available is as follows:

	Option P	**Option Q**
Installed cost of the system (Rs in lakhs)	150	120
Cost of cooling water for condenser (Rs in lakhs/year)	6	8
Cost of steam for reboiler (Rs in lakhs/year)	16	20

The annual fixed charge amounts to 12% of the installed cost. Based on the above information, what is the total annual cost (Rs in lakhs /year) of the better option?

(A) 40
(B) 42.4
(C) 92
(D) 128

Q.21 Standard pipes of different schedule numbers and standard tubes of different BWG numbers are available in the market. For a pipe / tube of a given nominal diameter, which one of the following statements is TRUE?

(A) Wall thickness increases with increase in both the schedule number and the BWG number
(B) Wall thickness increases with increase in the schedule number and decreases with increase in the BWG number
(C) Wall thickness decreases with increase in both the schedule number and the BWG number
(D) Neither the schedule number, nor the BWG number has any relation to wall thickness

Q.22 Terms used in engineering economics have standard definitions and interpretations. Which one of the following statements is INCORRECT?

(A) The profitability measure 'return on investment' does not consider the time value of money
(B) A cost index is an index value for a given time showing the cost at that time relative to a certain base time
(C) The 'six-tenths factor rule' is used to estimate the cost of an equipment from the cost of a similar equipment with a different capacity
(D) Payback period is calculated based on the payback time for the sum of the fixed and the working capital investment

Q.23 India has no elemental sulphur deposits that can be economically exploited. In India, which one of the following industries produces elemental sulphur as a by-product?

(A) Coal carbonisation plants
(B) Petroleum refineries
(C) Paper and pulp industries
(D) Iron and steel making plants

Previous Pathshala

Q.24 Two paper pulp plants P and Q use the same quality of bamboo as a raw material. The chemicals used in their digester are as follows:

	Plant P	**Plant Q**
NaOH	Yes	No
Na_2S	Yes	No
Na_2CO_3	Yes	Yes
$NaHCO_3$	No	Yes
Na_2SO_3	No	Yes

Which one of the following statements is CORRECT?

(A) Plant P and Plant Q both use the Sulfite process
(B) Plant P and Plant Q both use the Kraft process
(C) Plant P uses Sulfite process
(D) Plant P uses Kraft process

Q.25 Match the industrial processes in **Group-1**, with the catalyst materials in **Group-2**.

	Group-1		**Group-2**
P	Ethylene polymerisation	I	Nickel
Q	Petroleum feedstock cracking	II	Vanadium pentoxide
R	Oxidation of SO_2 to SO_3	III	Zeolite
S	Hydrogenation of oil	IV	Aluminium triethyl with titanium chloride promoter

(A) P-IV, Q-III, R-II, S-I
(B) P-I, Q-IV, R-III, S-II
(C) P-I, Q-II, R-III, S-IV
(D) P-II, Q-III, R-IV, S-I

Q. 26 – Q. 55 carry two marks each.

Q.26 A set of simultaneous linear algebraic equations is represented in a matrix form as shown below.

$$\begin{bmatrix} 0 & 0 & 0 & 4 & 13 \\ 2 & 5 & 5 & 2 & 10 \\ 0 & 0 & 2 & 5 & 3 \\ 0 & 0 & 0 & 4 & 5 \\ 2 & 3 & 2 & 1 & 5 \end{bmatrix} \begin{bmatrix} x_1 \\ x_2 \\ x_3 \\ x_4 \\ x_5 \end{bmatrix} = \begin{bmatrix} 46 \\ 161 \\ 61 \\ 30 \\ 81 \end{bmatrix}$$

The value (rounded off to the nearest integer) of x_3 is _____

Q.27 What is the solution for the second order differential equation $\frac{d^2y}{dx^2} + y = 0$, with the initial conditions $y\big|_{x=0} = 5$ and $\left.\frac{dy}{dx}\right|_{x=0} = 10$?

(A) $y = 5 + 10\sin x$
(B) $y = 5\cos x - 5\sin x$
(C) $y = 5\cos x + 10x$
(D) $y = 5\cos x + 10\sin x$

Previous Pathshala

Q.28 The model $y = mx^2$ is to be fit to the data given below.

x	1	$\sqrt{2}$	$\sqrt{3}$
y	2	5	8

Using linear regression, the value (rounded off to the second decimal place) of m is _____

Q.29 The Lagrange mean-value theorem is satisfied for $f(x) = x^3 + 5$, in the interval $(1, 4)$ at a value (rounded off to the second decimal place) of x equal to _____

Q.30 Values of $f(x)$ in the interval [0, 4] are given below.

x	0	1	2	3	4
$f(x)$	3	10	21	36	55

Using Simpson's 1/3 rule with a step size of 1, the numerical approximation (rounded off to the second decimal place) of $\int_0^4 f(x)\,dx$ is _____

Q.31 A jacketed stirred tank with a provision for heat removal is used to mix sulphuric acid and water in a steady state flow process. H_2SO_4 (l) enters at a rate of 4 kg/h at 25°C and H_2O (l) enters at a rate of 6 kg/h at 10°C. The following data are available:

Specific heat capacity of water = 4.2 kJ $kg^{-1}K^{-1}$.
Specific heat capacity of aqueous solution of 40 mass% H_2SO_4 = 2.8 kJ (kg solution)$^{-1}$ K^{-1}.
Assume the specific heat capacities to be independent of temperature.
Based on reference states of H_2SO_4 (l) and H_2O (l) at 25°C, the heat of mixing for aqueous solution of 40 mass% H_2SO_4 = – 650 kJ (kg H_2SO_4)$^{-1}$.

If the mixed stream leaves at 40°C, what is the rate of heat removal (in kJ/h)?

(A) 1802 (B) 2558 (C) 5702 (D) 6458

Q.32 An ideal gas is adiabatically and irreversibly compressed from 3 bar and 300 K to 6 bar in a closed system. The work required for the irreversible compression is 1.5 times the work that is required for reversible compression from the same initial temperature and pressure to the same final pressure. The molar heat capacity of the gas at constant volume is 30 J mol^{-1} K^{-1} (assumed to be independent of temperature); universal gas constant, R is 8.314 J mol^{-1} K^{-1}; ratio of molar heat capacities is 1.277. The temperature (in K, rounded off to the first decimal place) of the gas at the final state in the irreversible compression case is _____

Previous Pathshala

Q.33 A gas obeying the Clausius equation of state is isothermally compressed from 5 MPa to 15 MPa in a closed system at 400 K. The Clausius equation of state is $P = \frac{RT}{v-b(T)}$ where P is the pressure, T is the temperature, v is the molar volume and R is the universal gas constant. The parameter b in the above equation varies with temperature as $b(T) = b_0 + b_1 T$ with $b_0 = 4 \times 10^{-5}$ m^{3}mol^{-1} and $b_1 = 1.35 \times 10^{-7}$ m^{3}mol^{-1}K^{-1}. The effect of pressure on the molar enthalpy (h) at a constant temperature is given by $\left(\frac{\partial h}{\partial P}\right)_T = v - T\left(\frac{\partial v}{\partial T}\right)_P$. Let h_i and h_f denote the initial and final molar enthalpies, respectively. The change in the molar enthalpy $h_f - h_i$ (in J mol^{-1}, rounded off to the first decimal place) for this process is _____

Q.34 A binary system at a constant pressure with species '1' and '2' is described by the two-suffix Margules equation, $\frac{g^E}{RT} = 3x_1x_2$, where g^E is the molar excess Gibbs free energy, R is the universal gas constant, T is the temperature and x_1, x_2 are the mole fractions of species 1 and 2, respectively.

At a temperature T, $\frac{g_1}{RT} = 1$ and $\frac{g_2}{RT} = 2$, where g_1 and g_2 are the molar Gibbs free energies of pure species 1 and 2, respectively. At the same temperature, g represents the molar Gibbs free energy of the mixture. For a binary mixture with 40 mole % of species 1, the value (rounded off to the second decimal place) of $\frac{g}{RT}$ is _____

Q.35 Water (density=1000 kg m^{-3}) is pumped at a rate of 36 m^3/h, from a tank 2 m below the pump, to an overhead pressurized vessel 10 m above the pump. The pressure values at the point of suction from the bottom tank and at the discharge point to the overhead vessel are 120 kPa and 240 kPa, respectively. All pipes in the system have the same diameter. Take acceleration due to gravity, g = 10 m s^{-2}. Neglecting frictional losses, what is the power (in kW) required to deliver the fluid?

(A) 1.2 (B) 2.4 (C) 3.6 (D) 4.8

Q.36 An agitated cylindrical vessel is fitted with baffles and flat blade impellers. The power number for this system is given by $N_p = \frac{P}{\rho n^3 D^5}$ where P is the power consumed for the mixing, ρ is the density of the fluid, n is the speed of the impeller and D is the diameter of the impeller. The diameter of the impeller is 1/3rd the diameter of the tank and the height of liquid level is equal to the tank diameter. The impeller speed to achieve the desired degree of mixing is 4 rpm. In a scaled up design, the linear dimensions of the equipment are to be doubled, holding the power input per unit volume constant. Assuming the liquid to be Newtonian and N_p to be independent of Reynolds number, what is the impeller speed (in rpm) to achieve the same degree of mixing in the scaled up vessel?

(A) 0.13 (B) 1.26 (C) 2.52 (D) 3.82

Q.37 Consider a rigid solid sphere falling with a constant velocity in a fluid. The following data are known at the conditions of interest: viscosity of the fluid = 0.1 Pa s, acceleration due to gravity = 10 m s^{-2}, density of the particle = 1180 kg m^{-3} and density of the fluid = 1000 kg m^{-3}. The diameter (in mm, rounded off to the second decimal place) of the largest sphere that settles in the Stokes' law regime (Reynolds number $\leq$ 0.1), is _____

Previous Pathshala

Q.38 The characteristics curve (Head – Capacity relationship) of a centrifugal pump is represented by the equation $\Delta H_{\text{pump}} = 43.8 - 0.19Q$, where ΔH_{pump} is the head developed by the pump (in m) and Q is the flowrate (in m^3/h) through the pump. This pump is to be used for pumping water through a horizontal pipeline. The frictional head loss ΔH_{piping} (in m) is related to the water flowrate Q_L (in m^3/h) by the equation $\Delta H_{\text{piping}} = 0.0135Q_L^2 + 0.045Q_L$. The flowrate (in m^3/h, rounded off to the first decimal place) of water pumped through the above pipeline, is _____

Q.39 Water flows through a smooth circular pipe under turbulent conditions. In the viscous sub-layer, the velocity varies linearly with the distance from the wall. The Fanning friction factor is defined as, $f = \frac{\tau_w}{\rho \bar{u}^2/2}$ where τ_w is the shear stress at the wall of the pipe, ρ is the density of the fluid and $\bar{u}$ is the average velocity in the pipe. Water (density = 1000 kg m^{-3}, viscosity = 1×10^{-3} kg m^{-1} s^{-1}) flows at an average velocity of 1 m s^{-1} through the pipe. For this flow condition, the friction factor f is 0.005. At a distance of 0.05 mm from the wall of the pipe (in the viscous sub-layer), the velocity (in m s^{-1}, rounded off to the third decimal place), is _____

Q.40 In a 1-1 pass shell and tube exchanger, steam is condensing in the shell side at a temperature (T_s) of 135°C and the cold fluid is heated from a temperature (T_1) of 20°C to a temperature (T_2) of 90°C. The energy balance equation for this heat exchanger is

$$\ln \frac{T_s - T_1}{T_s - T_2} = \frac{UA}{\dot{m}c_p}$$

where U is the overall heat transfer coefficient, A is the heat transfer area, $\dot{m}$ is the mass flow rate of the cold fluid and c_p is its specific heat. Tube side fluid is in a turbulent flow and the heat transfer coefficient can be estimated from the following equation:

$$\text{Nu} = 0.023\ (\text{Re})^{0.8}(\text{Pr})^{1/3}$$

where Nu is the Nusselt number, Re is the Reynolds number and Pr is the Prandtl number. The condensing heat transfer coefficient in the shell side is significantly higher than the tube side heat transfer coefficient. The resistance of the wall to heat transfer is negligible. If only the mass flow rate of the cold fluid is doubled, what is the outlet temperature (in °C) of the cold fluid at steady state?

(A) 80.2 (B) 84.2 (C) 87.4 (D) 88.6

Previous Pathshala

Q.41

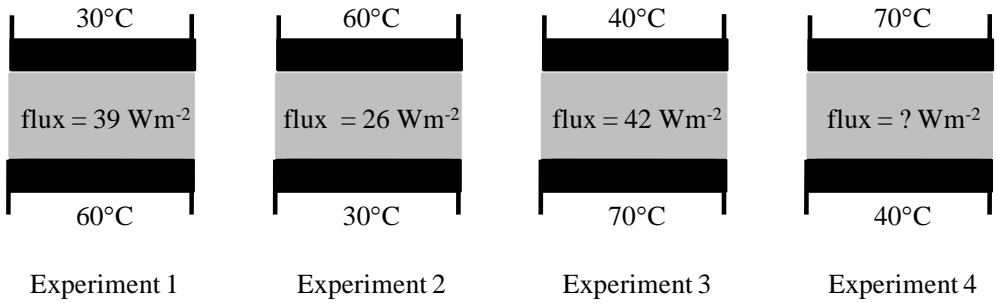

In an experimental setup, mineral oil is filled in between the narrow gap of two horizontal smooth plates. The setup has arrangements to maintain the plates at desired uniform temperatures. At these temperatures, ONLY the radiative heat flux is negligible. The thermal conductivity of the oil does not vary perceptibly in this temperature range. Consider four experiments at steady state under different experimental conditions, as shown in the figure below. The figure shows plate temperatures and the heat fluxes in the vertical direction.

What is the steady state heat flux (in W m^{-2}) with the top plate at 70°C and the bottom plate at 40°C?

(A) 26 (B) 39 (C) 42 (D) 63

Q.42 The space between two hollow concentric spheres of radii 0.1 m and 0.2 m is under vacuum. Exchange of radiation (uniform in all directions) occurs only between the outer surface (S_1) of the smaller sphere and the inner surface (S_2) of the larger sphere. The fraction (rounded off to the second decimal place) of the radiation energy leaving S_2, which reaches S_1 is _____

Q.43 A binary distillation column is to be designed using McCabe Thiele method. The distillate contains 90 mol% of the more volatile component. The point of intersection of the *q*-line with the equilibrium curve is (0.5, 0.7). The minimum reflux ratio (rounded off to the first decimal place) for this operation is _____

Previous Pathshala

Q.44

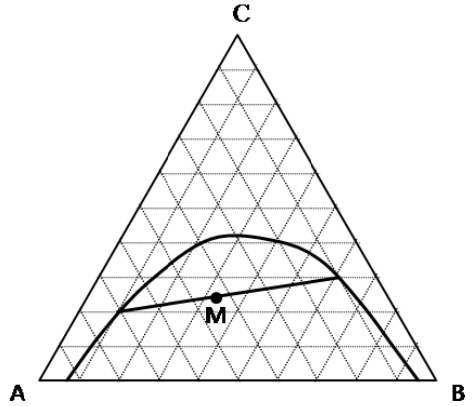

Solute C is extracted in a batch process from its homogenous solution of A and C, using solvent B. The combined composition of the feed and the extracting solvent is shown in the figure below as point M, along with the tie line passing through it. The ends of the tie line are on the equilibrium curve.

What is the selectivity for C?

(A) 3.5 (B) 7 (C) 10.5 (D) 21

Q.45 At 30°C, the amounts of acetone adsorbed at partial pressures of 10 and 100 mmHg are 0.1 and 0.4 kg acetone/kg activated carbon, respectively. Assume Langmuir isotherm describes the adsorption of acetone on activated carbon. What is the amount of acetone adsorbed (in kg per kg of activated carbon) at a partial pressure of 50 mmHg and 30°C?

(A) 0.23 (B) 0.25 (C) 0.30 (D) 0.35

Q.46 Consider the following two cases for a binary mixture of ideal gases A and B under steady state conditions. In Case 1, the diffusion of A occurs through non-diffusing B. In Case 2, equimolal counter diffusion of A and B occurs. In both the cases, the total pressure is 100 kPa and the partial pressures of A at two points separated by a distance of 10 mm are 10 kPa and 5 kPa. Assume that the Fick's first law of diffusion is applicable. What is the ratio of molar flux of A in Case 1 to that in Case 2?

(A) 0.58 (B) 1.08 (C) 1.58 (D) 2.18

Q.47 The liquid phase reversible reaction $A \rightleftharpoons B$ is carried out in an isothermal CSTR operating under steady state conditions. The inlet stream does not contain B and the concentration of A in the inlet stream is 10 mol/lit. The concentrations of A at the reactor exit, for residence times of 1 s and 5 s are 8 mol/lit and 5 mol/lit, respectively. Assume the forward and backward reactions are elementary following the first order rate law. Also assume that the system has constant molar density. The rate constant of the forward reaction (in s^{-1}, rounded off to the third decimal place) is _____

Q.48

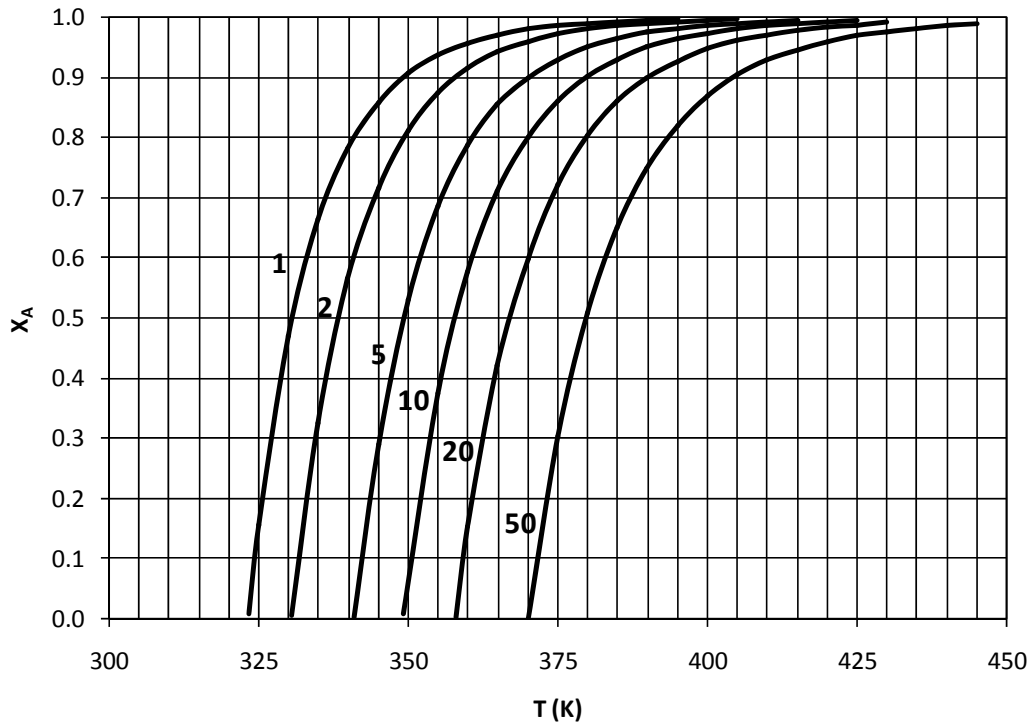

A liquid phase irreversible reaction $A \rightarrow B$ is carried out in an adiabatic CSTR operating under steady state conditions. The reaction is elementary and follows the first order rate law. For this reaction, the figure below shows the conversion (X_A) of A as a function of temperature (T) for different values of the rate of reaction ($-r_A$ in mol $m^{-3}s^{-1}$) denoted by the numbers to the left of each curve. This figure can be used to determine the rate of the reaction at a particular temperature, for a given conversion of A.

The inlet stream does not contain B and the concentration of A in the inlet stream is 5 mol/m^3. The molar feed rate of A is 100 mol/s. A steady state energy balance for this CSTR results in the following relation: $T = 350 + 25X_A$ where T is the temperature (in K) of the exit stream and X_A is the conversion of A in the CSTR. For an exit conversion of 80 % of A, the volume (in m^3, rounded off to the first decimal place) of CSTR required is _____

Previous Pathshala

Q.49 A porous pellet with Pt dispersed in it is used to carry out a catalytic reaction. Following two scenarios are possible.

Scenario 1: Pt present throughout the pores of the pellet is used for catalyzing the reaction.
Scenario 2: Pt present only in the immediate vicinity of the external surface of the pellet is used for catalyzing the reaction.

At a large value of Thiele modulus, which one of the following statements is TRUE?

(A) Since the reaction rate is much greater than the diffusion rate, *Scenario* 1 occurs

(B) Since the reaction rate is much greater than the diffusion rate , *Scenario* 2 occurs

(C) Since the reaction rate is much lower than the diffusion rate, *Scenario* 1 occurs

(D) Since the reaction rate is much lower than the diffusion rate, *Scenario* 2 occurs

Q.50

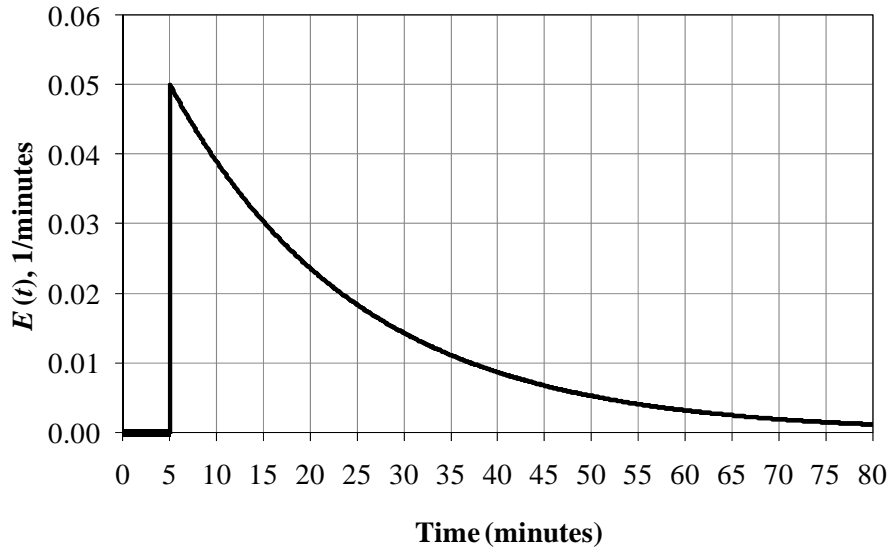

A CSTR has a long inlet pipe. A tracer is injected at the entrance of the pipe. The *E*-curve obtained at the exit of the CSTR is shown in the figure below.

Assuming plug flow in the inlet pipe, the ratio (rounded off to the second decimal place) of the volume of the pipe to that of the CSTR is _____

Q.51 A liquid flows through an "equal percentage" valve at a rate of 2 m^3/h when the valve is 10% open. When the valve opens to 20% the flowrate increases to 3 m^3/h. Assume that the pressure drop across the valve and the density of the liquid remain constant. When the valve opens to 50%, the flowrate (in m^3/h, rounded off to the second decimal place) is_____

Previous Pathshala

Q.52 A PI controller with integral time constant of 0.1 min is to be designed to control a process with transfer function

$$G_p(s) = \frac{10}{s^2 + 2s + 100}$$

Assume the transfer functions of the measuring element and the final control element are both unity $(G_m = 1, G_f = 1)$. The gain (rounded off to the first decimal place) of the controller that will constitute the critical condition for stability of the PI feedback control system is _____

Q.53

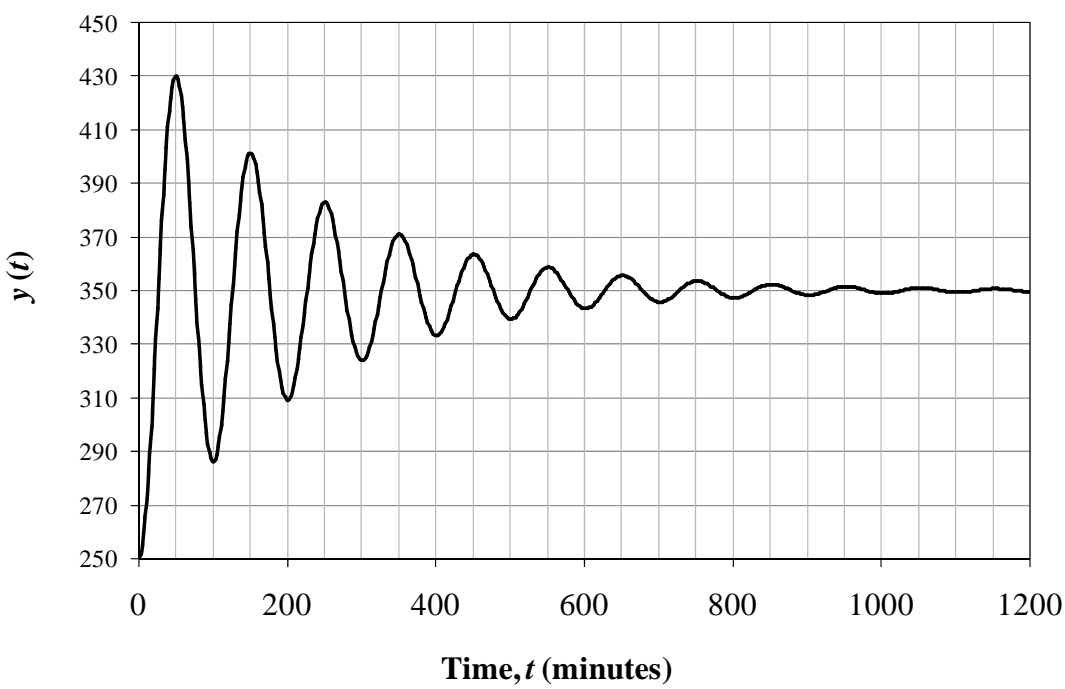

For a unit step input, the response of a second order system is

$$y(t) = K_p\left[1 - \frac{1}{\sqrt{1-\zeta^2}} e^{-\frac{\zeta t}{\tau}} \sin\left(\frac{\sqrt{1-\zeta^2}}{\tau} t + \phi\right)\right]$$

where, K_p is the steady state gain, ζ is the damping coefficient, τ is the natural period of oscillation and ϕ is the phase lag. The overshoot of the system is $\exp\left(-\frac{\pi\zeta}{\sqrt{1-\zeta^2}}\right)$. For a unit step input, the response of the system from an initial steady state condition at $t = 0$ is shown in the figure below.

What is the natural period of oscillation (in seconds) of the system?

(A) 15.9 (B) 50 (C) 63.2 (D) 100

Q.54 A vertical cylindrical tank with a flat roof and bottom is to be constructed for storing 150 m^3 of ethylene glycol. The cost of material and fabrication for the tank wall is Rs 6000 per m^2 and the same for the roof and the tank bottom are Rs 2000 and Rs 4000 per m^2, respectively. The cost of accessories, piping and instruments can be taken as 10% of the cost of the wall. 10% of the volume of the tank needs to be kept free as vapour space above the liquid storage. What is the optimum diameter (in m) for the tank?

(A) 3.5 (B) 3.9 (C) 7.5 (D) 7.8

Previous Pathshala

Q.55 A catalytic reforming plant produces hydrogen and benzene from cyclohexane by de-hydro aromatisation. In order to increase the production of hydrogen, the owner plans to change the process to steam reforming of the same feedstock that produces hydrogen and carbon dioxide. Stoichiometrically, what is the maximum ratio of pure hydrogen produced in the proposed process to that in the existing process?

(A) 1 (B) 2 (C) 5 (D) 6

END OF THE QUESTION PAPER

Previous Pathshala

Q. No	Type	Section	Key	Marks
1	MCQ	GA	B	1
2	MCQ	GA	A	1
3	MCQ	GA	D	1
4	MCQ	GA	C	1
5	MCQ	GA	B	1
6	MCQ	GA	C	2
7	MCQ	GA	C	2
8	MCQ	GA	C	2
9	MCQ	GA	A	2
10	MCQ	GA	C	2
1	MCQ	CH	C	1
2	MCQ	CH	A	1
3	MCQ	CH	D	1
4	MCQ	CH	B	1
5	NAT	CH	-58.1 : -57.9	1
6	MCQ	CH	C	1
7	MCQ	CH	A	1
8	NAT	CH	9.9 : 10.1	1
9	NAT	CH	3.88 : 3.92	1
10	MCQ	CH	C	1
11	NAT	CH	0.39 : 0.41	1
12	MCQ	CH	D	1
13	MCQ	CH	C	1
14	NAT	CH	1.99 : 2.01	1
15	MCQ	CH	C	1
16	NAT	CH	28.0 : 29.0	1
17	MCQ	CH	D	1
18	MCQ	CH	C	1
19	MCQ	CH	D	1
20	MCQ	CH	A	1
21	MCQ	CH	B	1
22	MCQ	CH	D	1
23	MCQ	CH	B	1
24	MCQ	CH	D	1
25	MCQ	CH	A	1
26	NAT	CH	14.9 : 15.1	2
27	MCQ	CH	D	2
28	NAT	CH	2.25 : 2.72	2
29	NAT	CH	2.6 : 2.7	2
30	NAT	CH	94.5 : 94.8	2
31	MCQ	CH	A	2
32	NAT	CH	371.0 : 375.0	2
33	NAT	CH	399.9 : 400.1	2
34	NAT	CH	1.63 : 1.67	2
35	MCQ	CH	B	2
36	MCQ	CH	C	2
37	NAT	CH	2.05 : 2.25	2
38	NAT	CH	48.5 : 49.5	2
39	NAT	CH	0.12 : 0.13	2

40	MCQ	CH	B	2
41	MCQ	CH	A	2
42	NAT	CH	0.245 : 0.255	2
43	NAT	CH	0.98 : 1.02	2
44	MCQ	CH	C	2
45	MCQ	CH	C	2
46	MCQ	CH	B	2
47	NAT	CH	0.255 : 0.280	2
48	NAT	CH	7.9 : 8.1	2
49	MCQ	CH	B	2
50	NAT	CH	0.23 : 0.27	2
51	NAT	CH	10.00 : 10.25	2
52	NAT	CH	2.49 : 2.51	2
53	MCQ	CH	MTA	2
54	MCQ	CH	D	2
55	MCQ	CH	D	2